トランプのマークの数を数えて足し算をしましょう ⑥

J=11 Q=12 K=13で数えてください

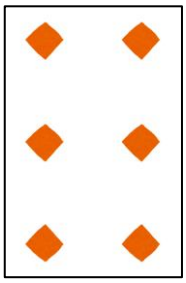
＋
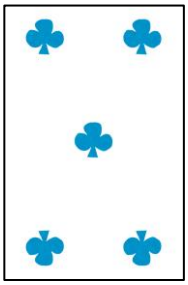
＝

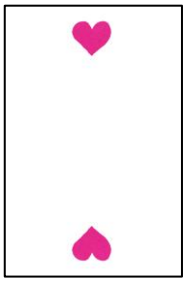
＋
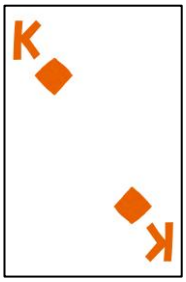

＝

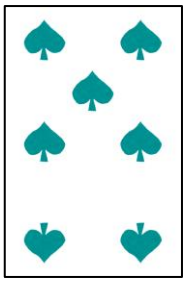
＋
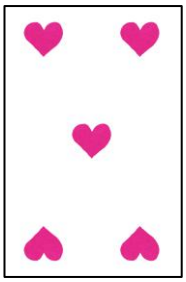
＝

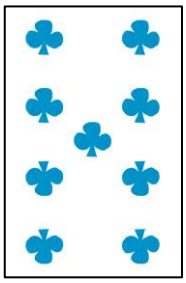
＋
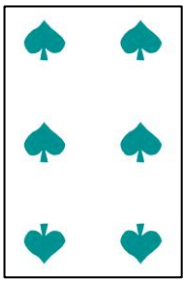
＝

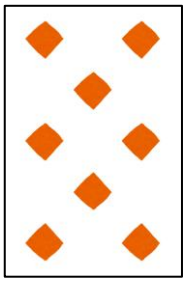
＋
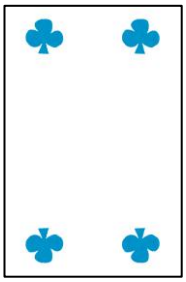
＝

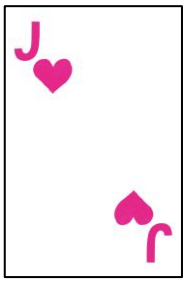

＋
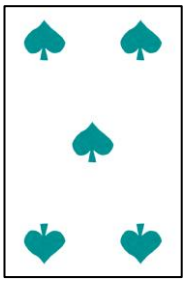
＝