トランプのマークの数を数えて足し算をしましょう ⑤

J=11 Q=12 K=13で数えてください

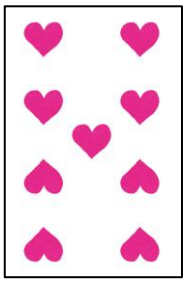
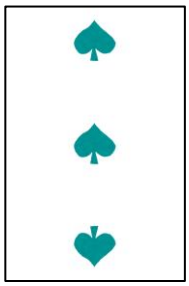

＋ ＝

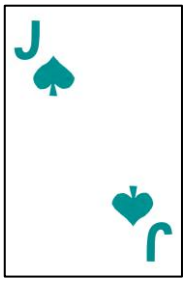
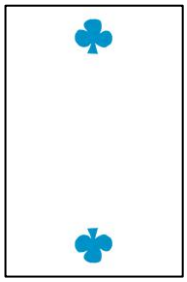

＋ ＝

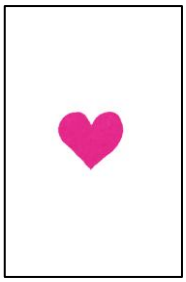
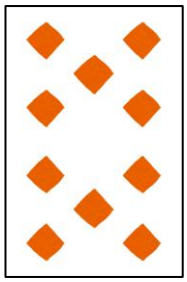

＋ ＝

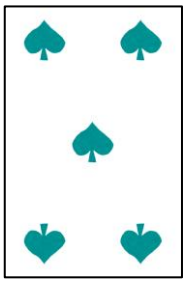
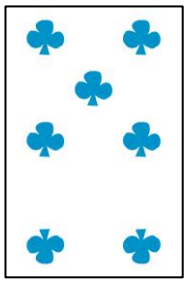

＋ ＝

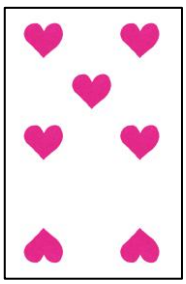
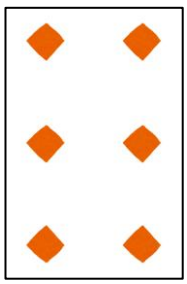

＋ ＝

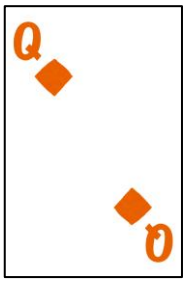
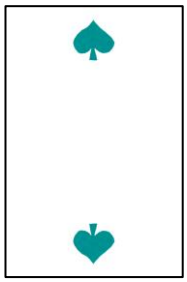

＋ ＝