トランプのマークの数を数えて足し算をしましょう ②

J=11 Q=12 K=13で数えてください

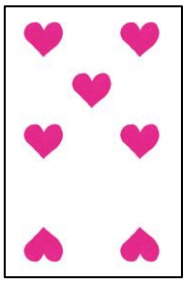

＋

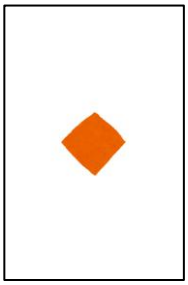

＝

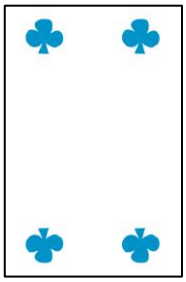

＋

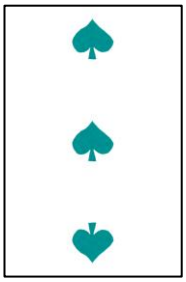

＝

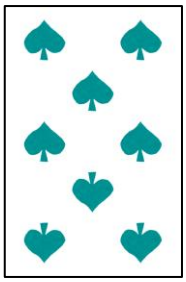

＋

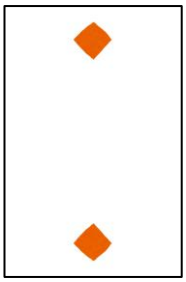

＝

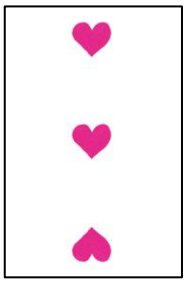

＋

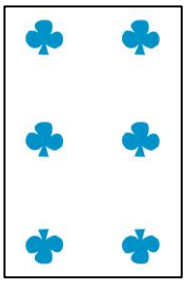

＝

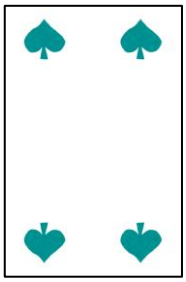

＋

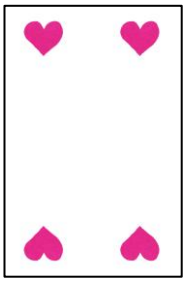

＝

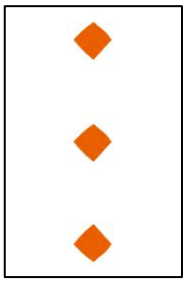

＋

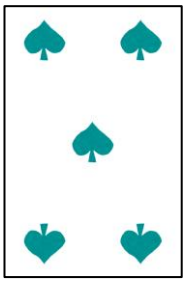

＝